Spirit of Math®

Releasing the Genius®

IN COLLABORATION WITH

smile

Developed by

Stanford University

GRADE 1

Spirit of Math International Contest 2021

In collaboration with SMILE developed by Stanford University

INSTRUCTIONS

1. You have **30 minutes** to write the contest.
2. The contest is multiple-choice with four choices for each question.
3. Write the CAPITAL letter of the answer you choose on the line to the right of each question and fill in the corresponding circle on the SoM Answer Sheet.
4. Each question answered correctly is worth one mark, and the sum of the correct answers is the score.
5. Marks are not taken off for wrong answers.
6. No calculators or other counting tools are allowed.

Student Name: _____

Score: /20

1) $7 + 3 + 6 + 4 = ?$

A) 5 B) 10 C) 20 D) 22 _____

2) Which month comes right before December?

A) February B) January C) March D) November _____

3) If Marlie is 6 years old today, how old will she be in a year?

A) 5 B) 7 C) 8 D) 9 _____

4) Max picked 10 apples. His mother took 8 of his apples to bake in a pie. How many apples does Max have left?

A) 1 B) 2 C) 4 D) 8 _____

5) Which number is less than 157?

A) 175 B) 201 C) 165 D) 155 _____

6) Lily's art show was open for one full day. How many hours was her art show open for?

A) 8 B) 12 C) 24 D) 60 _____

7) Gary saw five bicycles with two wheels each at the park. He counted all their wheels. How many wheels did he count?

A) 2 B) 5 C) 10 D) 20 _____

Space for rough work

©2020 Spirit of Math Schools® Inc.

8) Find the next number in this pattern: 8, 12, 16, 20, ___

A) 18 B) 22 C) 24 D) 28 _____

9)

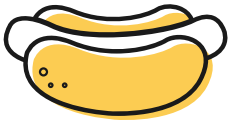

Four friends are sharing a hot dog. How many parallel cuts must be made so everyone gets a piece?
Remember: parallel cuts never cross!

A) 3 B) 4 C) 5 D) 6 _____

10) Barry, Jerry, and Harry ran a race. Jerry was the fastest runner. Barry was not in third place. Who came in second?

A) Barry B) Harry C) Larry D) Jerry _____

11) Four friends went fishing. All but three of them caught a fish. How many of them did not catch a fish?

A) 1 B) 2 C) 3 D) 4 _____

12)

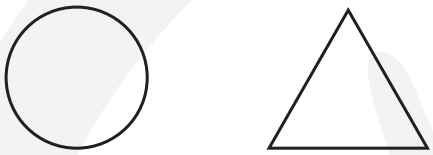

Jacob has two shapes, a circle and a triangle. If one of the shapes is not a circle, what is the other one?

A) A circle B) A triangle C) A square D) Jacob _____

Space for rough work

©2020 Spirit of Math Schools® Inc.

13) If yesterday was Tuesday, what day is tomorrow? What is the best question to ask to help you logically solve this problem?

A) How do you spell "Tuesday"?
B) How many days are in a week?
C) How long is Tuesday?
D) What day is today?

____

14)

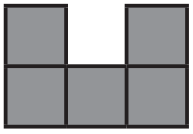

Lena has two pieces of a puzzle that fit together to make a rectangle. If this is one of the pieces, which of the following could **not** be her other piece?

A) 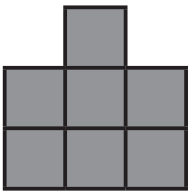

B) 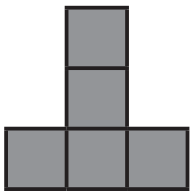

C) 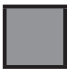

D) 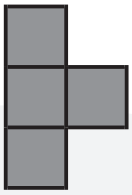

____

Space for rough work

©2020 Spirit of Math Schools® Inc.

15) Elaine has 22 crayons. She gives two of her crayons to her sister and then gives half of what is left to her brother. How many crayons does Elaine give to her brother?

A) 9 B) 10 C) 11 D) 12 ____

16) All 24 students in Mr. Henry's mathematics class like addition, subtraction, or both. If 14 like addition and 15 like subtraction, how many like both?

A) 5 B) 6 C) 7 D) 8 ____

17) Caleb's birthday is three days after two days before five days after April 14th. When is Caleb's birthday?

A) April 18th B) April 19th C) April 20th D) April 21st ____

Space for rough work

©2020 Spirit of Math Schools® Inc.

18)

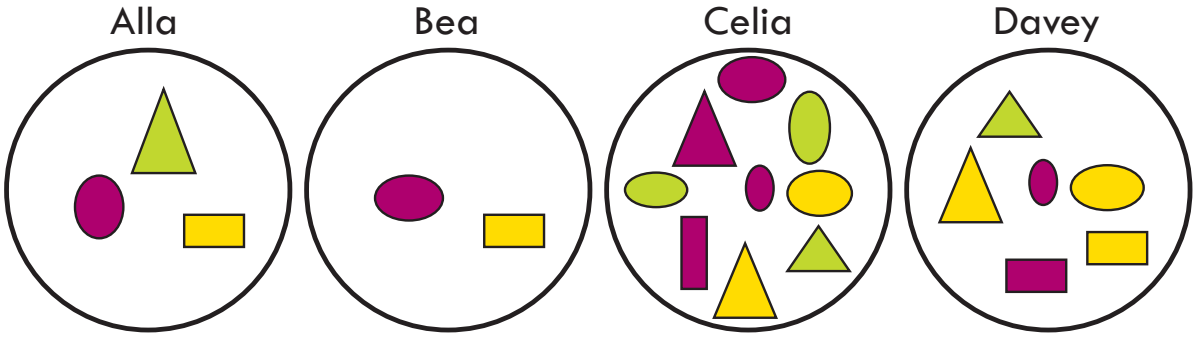

Alla, Bea, Celia, and Davey each have some shapes, as shown in the picture below. Celia and Davey want to give some of their shapes to the others so everyone has the same number of shapes. How many shapes do Celia and Davey need to give to the others in total?

A) 4 B) 5 C) 6 D) 7 ____

19) Dave the Dove was flying 10 metres above the ground. He flew up 20 metres, then he flew down 5 metres, then he flew up 15 metres, then he flew down 10 metres. Then Dave spots a bird 5 metres above him. How many metres above the ground is the bird?

A) 25 m B) 30 m C) 35 m D) 45 m ____

Space for rough work

©2020 Spirit of Math Schools® Inc.

20)

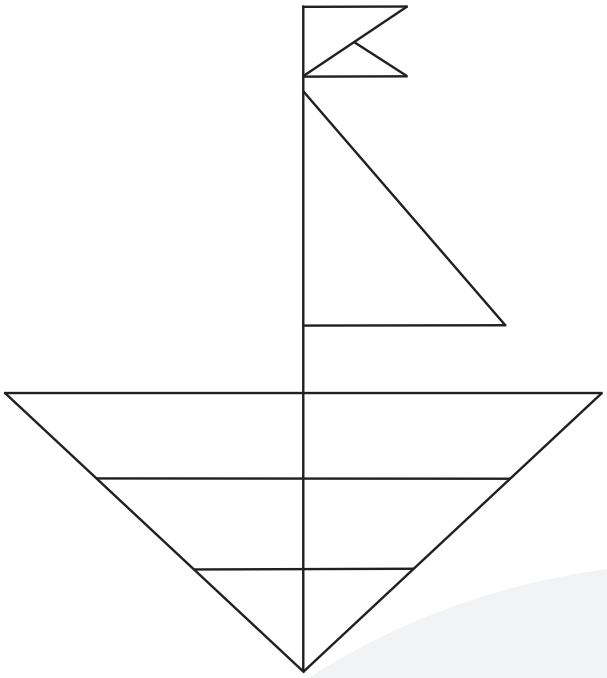

How many triangles of all sizes are in this diagram?

A) 10 B) 12 C) 13 D) 14 ____

Space for rough work

©2020 Spirit of Math Schools® Inc.

To promote co-operation, inspire confidence and Release the Genius® in every child.

For more information, please visit:

spiritofmathcontest.com

/spiritofmath