Spirit of Math®

Releasing the Genius®

IN COLLABORATION WITH

smile

Developed by

Stanford University

GRADE 2

Spirit of Math International Contest 2021

In collaboration with SMILE developed by Stanford University

INSTRUCTIONS

1. You have **30 minutes** to write the contest.
2. The contest is multiple-choice with four choices for each question.
3. Write the CAPITAL letter of the answer you choose on the line to the right of each question and fill in the corresponding circle on the SoM Answer Sheet.
4. Each question answered correctly is worth one mark, and the sum of the correct answers is the score.
5. Marks are not taken off for wrong answers.
6. No calculators or other counting tools are allowed.

Student Name: _____

Score: /20

1) $3 + 7 + 4 + 6 + 9 + 11 = ?$

A) 20 B) 30 C) 36 D) 40 _____

2) Two hundred twenty-two can be written as:

A) 22 B) 222 C) 2222 D) 22222 _____

3) What is the next number in this pattern? 1, 3, 5, 7, ___

A) 6 B) 9 C) 11 D) 13 _____

4) Ava drew a square and a triangle on the chalkboard. Altogether, how many sides are on the shapes Ava drew?

A) 5 B) 6 C) 7 D) 8 _____

5)

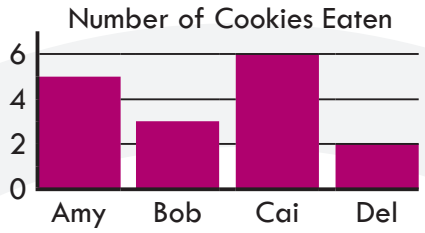

The graph to the right shows the number of cookies eaten by several students. Who ate the least number of cookies?

A) Amy B) Bob C) Cai D) Del _____

6) If one metre is equal to 100 centimetres, what is half a metre equal to?

A) 10 centimetres C) 50 centimetres

B) 25 centimetres D) 75 centimetres _____

Space for rough work

©2020 Spirit of Math Schools® Inc.

7)

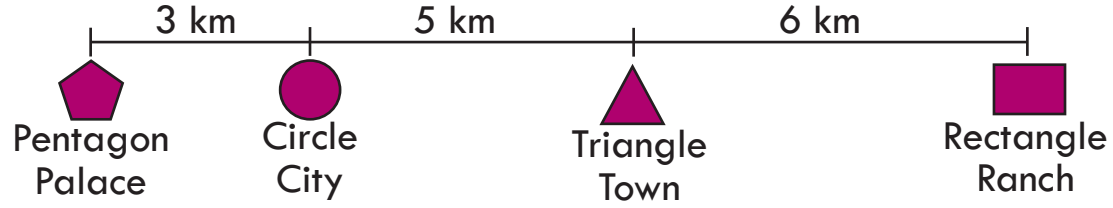

What is the total distance from Rectangle Ranch to Circle City?

A) 8 km B) 11 km C) 13 km D) 14 km _____

8) Leon scored five points in a basketball game and Leah scored three less points than Leon. How many points did they score in total?

A) 7 B) 8 C) 9 D) 13 _____

9) Mary planted 3 rows of seeds in her garden with 4 seeds in each row. How many seeds did Mary plant?

A) 9 B) 10 C) 12 D) 14 _____

10) Suren is eight years old and his dad is five times older than him. Suren's uncle is four years younger than Suren's dad. How old is Suren's uncle?

A) 24 B) 28 C) 30 D) 36 _____

Space for rough work

©2020 Spirit of Math Schools® Inc.

11)

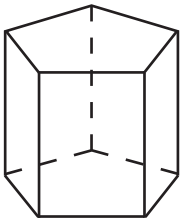

How many flat surfaces (faces) does this shape have?

A) 5 B) 6 C) 7 D) 10 ____

12) Mack E. Rel loves fishing. One day he caught 14 fish and put all but six fish back into the water. How many fish were put back into the water? Which question below requires the correct logical thinking to solve this problem?

A) How many fish did he catch?
B) How big is the lake?
C) How many fish are in the lake?
D) How many fish were not put back into the water? ____

13) Frazie decided to paint some consecutive school lockers. She knows that consecutive numbers are numbers that follow each other in order, without gaps (for example: 3, 4, 5, 6). Frazie painted all the lockers numbered consecutively from 8 to 21. How many lockers did she paint?

A) 13 B) 14 C) 15 D) 16 ____

14) Neha's birthday is two days before one week after May 15th. When is Neha's birthday?

A) May 10th B) May 20th C) May 21st D) May 22nd ____

Space for rough work

©2020 Spirit of Math Schools® Inc.

15) Mrs. Cakie loves baking. One day, she baked 13 cupcakes. Ten had chocolate icing, seven had sprinkles, and some had both. How many cupcakes had both chocolate icing and sprinkles?

A) 4 B) 5 C) 6 D) 7 _____

16) What number does the circle represent?

△ + △ + △ = 30

△ + □ + △ = 25

○ + □ = 20

○ = ?

A) 5 B) 10 C) 15 D) 20 _____

17) Marrie went to the zoo and saw ostriches and spiders. She noticed that an ostrich has two legs and a spider has eight legs. If she counted 9 heads and 30 legs, how many spiders did Marrie see?

A) 2 B) 3 C) 4 D) 6 _____

Space for rough work

©2020 Spirit of Math Schools® Inc.

18) Stephanie has three red cards, four green cards, six blue cards, and eight yellow cards in a bag. What is the smallest number of cards Stephanie must pull out without looking to be sure that she has at least one green card?

A) 4 B) 17 C) 18 D) 20 _____

19)

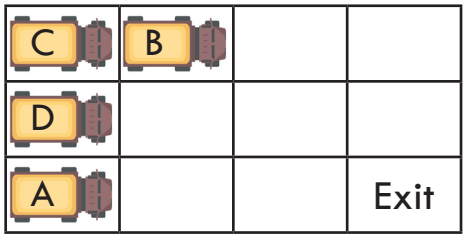

Trucks can only move in the direction they are facing. After following the instructions below, which truck will end in the rectangle marked "Exit"?

Instructions:

1. Move forward one space.
2. Turn right.
3. Move forward one space.
4. Turn left.
5. Move forward two spaces.

A) Truck A B) Truck B C) Truck C D) Truck D _____

Space for rough work

©2020 Spirit of Math Schools® Inc.

20)

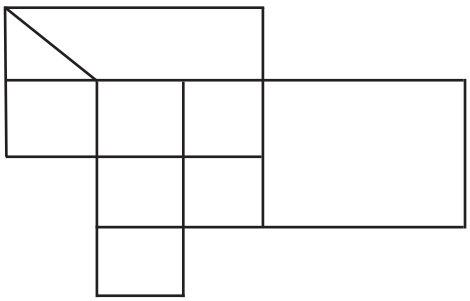

How many rectangles of all sizes are there in the following diagram?

A) 18 B) 19 C) 20 D) 21 _____

Space for rough work

©2020 Spirit of Math Schools® Inc.

To promote co-operation, inspire confidence and Release the Genius® in every child.

For more information, please visit:

spiritofmathcontest.com

/spiritofmath