Spirit of Math®

Releasing the Genius®

IN COLLABORATION WITH

smile

Developed by

Stanford University

GRADE 4

Spirit of Math International Contest 2020

In collaboration with SMILE developed by Stanford University

INSTRUCTIONS

1. You have **45 minutes** to write the contest.
2. The contest is multiple-choice with four choices for each question.
3. Write the CAPITAL letter of the answer you choose on the line to the right of each question and fill in the corresponding circle on the SoM Answer Sheet.
4. Each question answered correctly is worth one mark, and the sum of the correct answers is the score.
5. Marks are not taken off for wrong answers.
6. No calculators or other counting tools are allowed.

Student Name: _____

Score: /30

1) $25 + 16 + 34 + 75 = ?$

A) 100 B) 150 C) 200 D) 207 _____

2) What is the next term in this sequence: 1, 12, 23, 34, ___

A) 43 B) 44 C) 45 D) 46 _____

3) Kim saw three dogs and five people at the park. She counted all their legs. How many legs did she count?

A) 8 B) 16 C) 22 D) 32 _____

4)

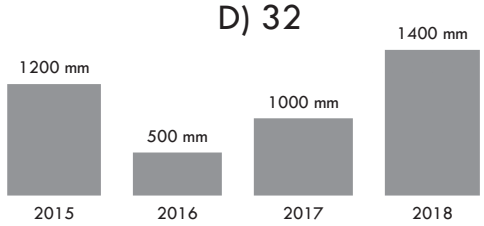

The graph on the right shows the amount of rainfall from 2015 to 2018. Which year had the most rainfall?

A) 2015 B) 2016 C) 2017 D) 2018 _____

5) $5 \times 2 \times 10 \times 0 \times 5 \times 2 \times 10 = ?$

A) 0 B) 100 C) 1000 D) 10000 _____

6)

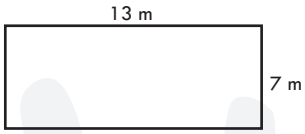

Raya walked twice around the perimeter of her garden fence. How far did Raya walk?

A) 20 m B) 30 m C) 60 m D) 80 m _____

7) Yehan rounded her favourite number to the nearest hundred, resulting in 1300. Which of the following could be Yehan's favourite number?

A) 1295 B) 1395 C) 1400 D) 12 950 _____

Space for rough work

©2020 Spirit of Math Schools® Inc.

8) Miki cuts her banana into 20 pieces using parallel cuts. How many cuts does she make?

A) 10 B) 19 C) 20 D) 21 ____

9) What is the number of sides in one triangle plus the number of sides in two rectangles minus the number of sides in one pentagon?

A) 2 B) 6 C) 10 D) 12 ____

10) What is the missing number in 16 + ___ = 7?

A) –23 B) –9 C) 9 D) 11 ____

11) My birthday is May 3rd. What is the date one week after two days before my birthday?

A) April 28th B) May 5th C) May 8th D) May 10th ____

12) Kenyata sees **Math is fun!** in the reflection of his T-shirt in the mirror. What is printed on his T-shirt?

A) **Math is fun!** B) **Math is fun!** C) **Math is fun!** D) **Math is fun!** ____

13) Scoring Scott scored 15 goals in each of his first five soccer games. What does he need to score in his next game to have an average of 16?

A) 16 B) 21 C) 75 D) 96 ____

14) At Learn A Lot School there are 300 students who enjoy drama, 600 who enjoy music, and 100 who enjoy both drama and music. How many students attend Learn A Lot School?

A) 700 B) 800 C) 900 D) 1000 ____

Space for rough work

©2020 Spirit of Math Schools® Inc.

15) Students at Ont. IME Academy must arrive at school exactly 9 hours and 99 minutes before 9 p.m. At what time must they arrive?

A) 10:21 a.m. B) 10:27 a.m. C) 10:39 a.m. D) 11:27 a.m. ____

16) $39 \div 11 \div 3 \times 22 \div 13 \times 9 = ?$

A) 18 B) 54 C) 108 D) 3759 ____

17) After Ana's birthday party, 20 friends hugged each other once to say goodbye. How many hugs were given altogether?

A) 20 B) 21 C) 190 D) 210 ____

18) Lola is choosing a shirt to wear to school. She has 6 white, 9 black, 5 blue, 11 green, and 14 red shirts. It is too dark in her room to see the colours. How many does she need to take out to be sure she has taken out at least 1 green shirt?

A) 1 B) 11 C) 34 D) 35 ____

19) How many different ways can you arrange the letters in BANANA including the way that spells banana?

A) 60 B) 120 C) 144 D) 720 ____

20) Serena has 24 toy trains: 8 are cargo trains, 10 are light rail, and 6 are passenger. What is the probability she will choose a cargo or passenger train to play with?

A) $\frac{2}{3}$ B) $\frac{3}{4}$ C) $\frac{5}{12}$ D) $\frac{7}{12}$ ____

Space for rough work

©2020 Spirit of Math Schools® Inc.

21) Calculate $9 + 27 \div \left(5 - \sqrt{4}\right)^2$

A) 4 B) 12 C) 90 D) 144 _____

22) Daring Danny played his guitar for 1 minute on February 1st, 2 minutes on February 2nd, 3 minutes on February 3rd and so on until the end of the last day of February 2020. How many minutes in all did he play?

A) 28 B) 406 C) 435 D) 450 _____

23) What is a third of a third of a third of a pie? Which question below requires the correct logical thinking to answer this problem?

A) Do I add or multiply?
B) What is the equation?
C) How much of the pie is there?
D) What is a third of a third? _____

24)

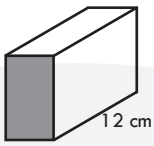

The volume of this solid with integer side lengths is 360 cm^3. If one side is 12 cm, what is its possible height?

A) 6 cm B) 12 cm C) 24 cm D) 60 cm _____

25) Coco writes two numbers with the digits 0, 1, 2, 3, 4, 5 and 6. One number has four digits and the other has three digits. Each digit is used only once. When she adds these two numbers, what is the smallest sum Coco could get?

A) 809 B) 1271 C) 1281 D) 1479 _____

Space for rough work

©2020 Spirit of Math Schools® Inc.

26)

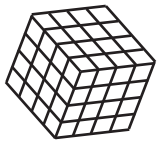

A large cube is made up of 64 smaller cubes glued together as shown in the picture. How many smaller cubes have only two faces without glue?

A) 8 B) 16 C) 24 D) 32 ____

27) Gold leaf is made by hammering pure gold into extremely thin sheets. You cut the gold leaf into many squares of two sizes worth either \$100 or \$200 each. Which of the following options is worth the most?

A) 1 kg of the \$100 squares B) $\frac{1}{2}$ kg of the \$200 squares C) They are worth the same D) Not enough information given ____

28) On Rajiv's street, houses are numbered consecutively. Odd-numbered houses are painted blue and even-numbered houses are painted yellow. If Rajiv counted 31 houses and stopped counting at the house numbered 230, what was the number of the first blue house he counted?

A) 197 B) 199 C) 201 D) 202 ____

Space for rough work

©2020 Spirit of Math Schools® Inc.

29) Mrs. Jones gives her Grade 4 class a test every 14 school days. Mr. Goodyear gives his Grade 5 class a test every 30 school days. If both classes have a test on Day 10 of school, when is the next school day they will have a test on the same day?

A) 35 B) 60 C) 210 D) 220 ____

30)

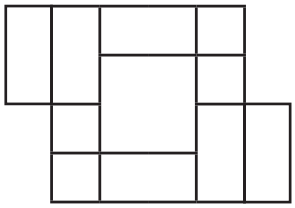

How many rectangles of all sizes are in this shape?

A) 27 B) 28 C) 29 D) 30 ____

Space for rough work

©2020 Spirit of Math Schools® Inc.

To promote co-operation, inspire confidence and Release the Genius® in every child.

For more information, please visit:

spiritofmathcontest.com

/spiritofmath